FRA-ICE

THE FRACTION AND DICE GAME

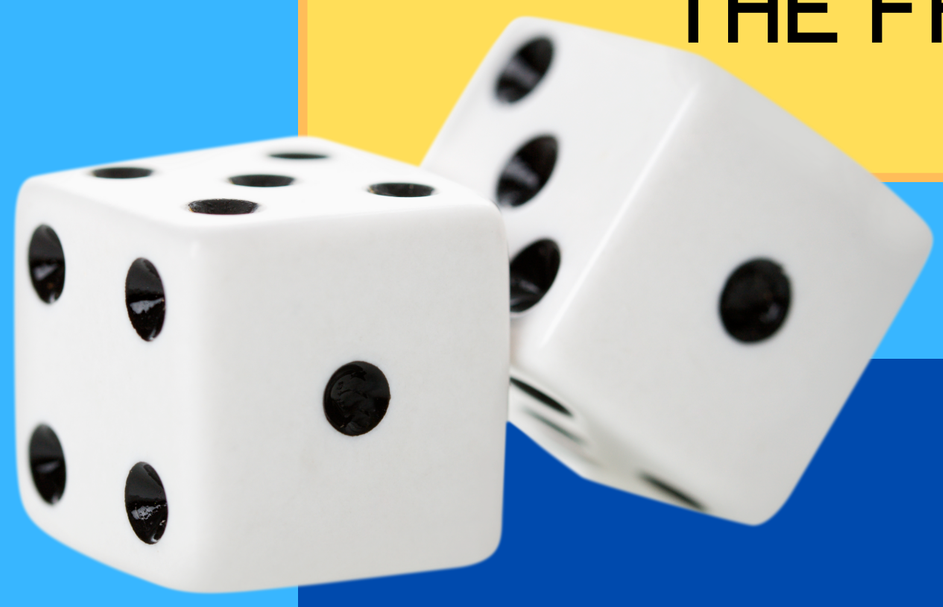

Can you tell what fraction is greater?

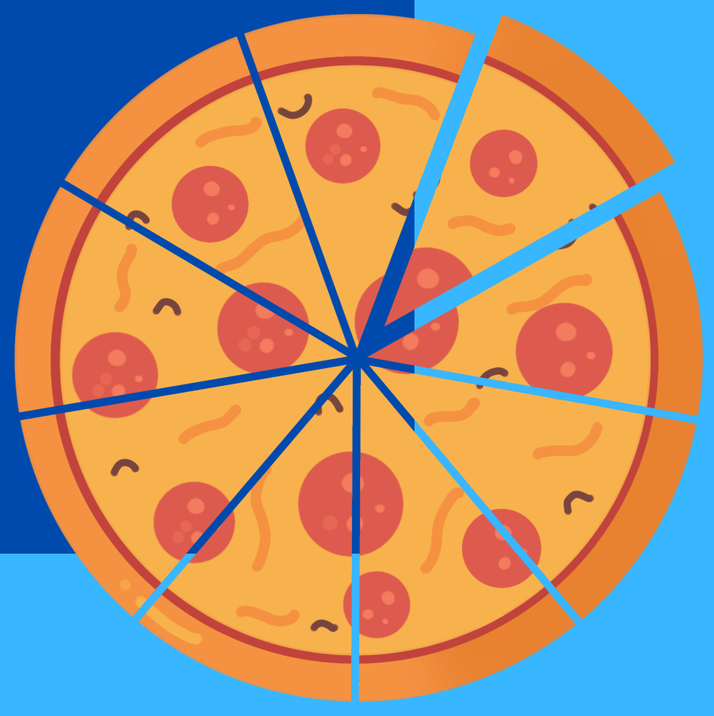

Roll the dice, write the fraction, and see who wins!

MRS. PESCOLLA + MS. THRELFALL